Name: _____
Class/Block: _____ Date: _____

Solve Using the Trace Method

Use the *Solving Equations Using the Trace Method (2)* applet to solve the following equations:

Predict the solution using the graph. Solve for x. Check your solution with the tool.
Record all the steps of the solution.

1.

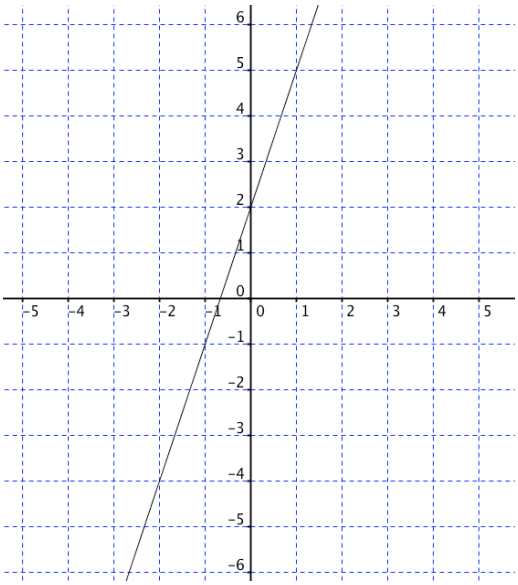

3x + 2 = 5

2.

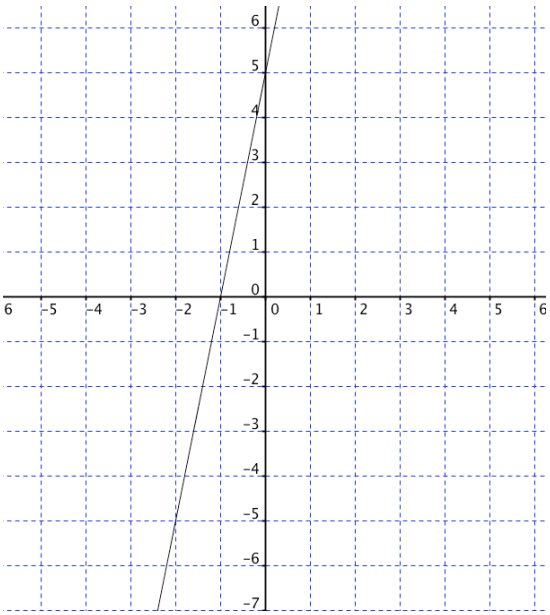

-2x + 4 = -2

This resource was collaboratively designed by OER in Mathematics Professional Development Project partners from Maine RSU#54 & RSU#11 and staff from Education Development Center, Inc. This work is licensed under the Creative Commons Attribution-Non Commercial-Share Alike 3.0 License.

Name: _____
Class/Block: _____ Date: _____

3.

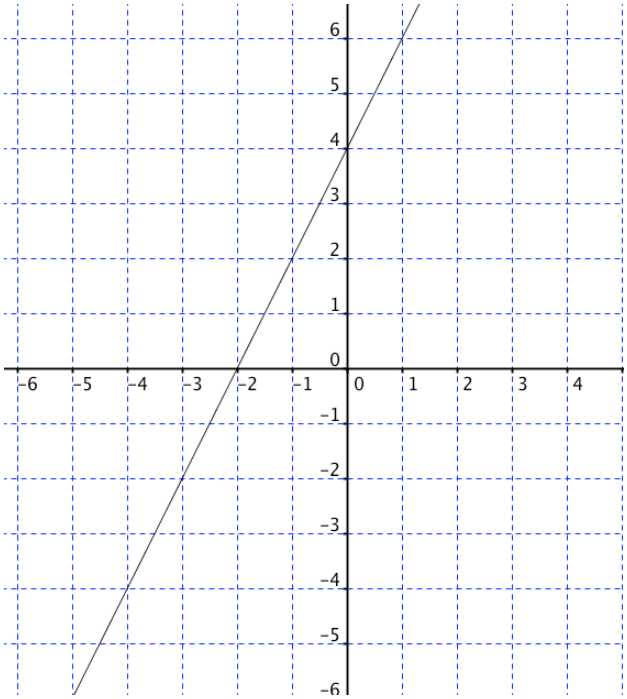

4x -5 = 3

4.

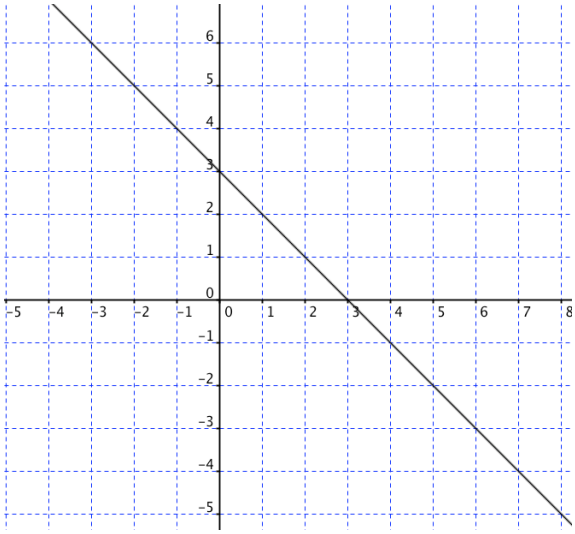

–x + 3 = -3

This resource was collaboratively designed by OER in Mathematics Professional Development Project partners from Maine RSU#54 & RSU#11 and staff from Education Development Center, Inc. This work is licensed under the Creative Commons Attribution-Non Commercial-Share Alike 3.0 License.