Representing Rational Numbers

Name:
Class:

Is it $\frac{1}{4}$?

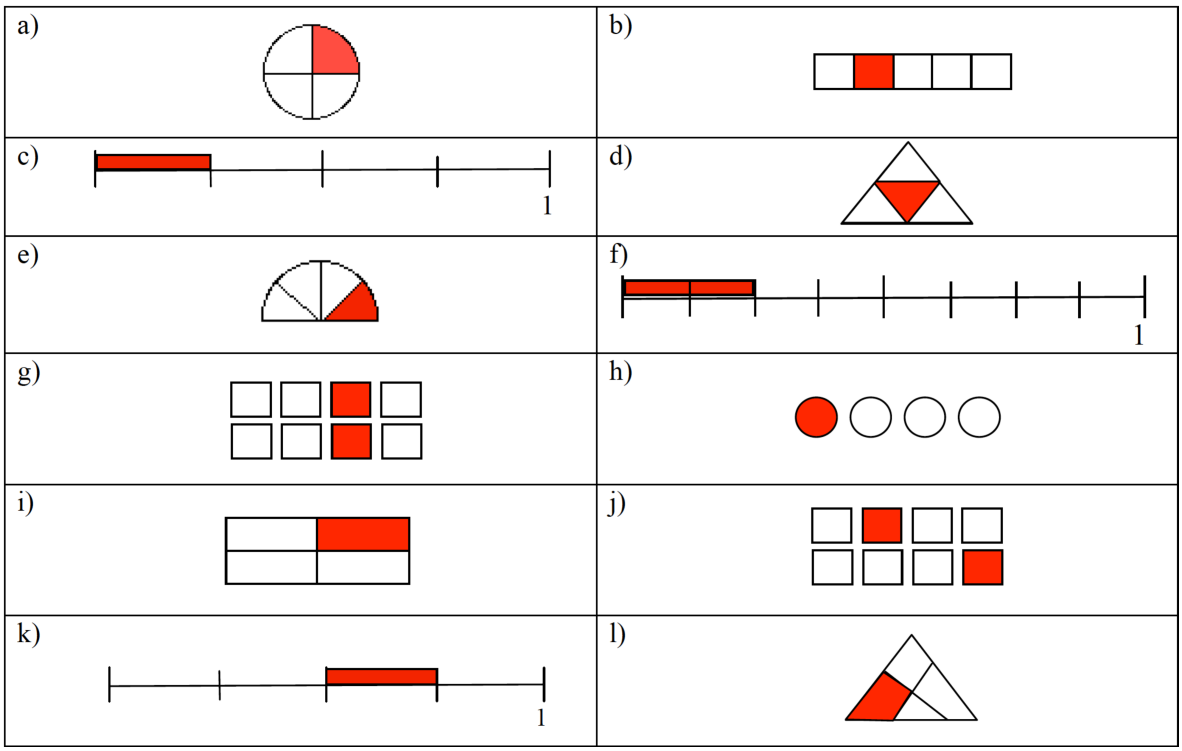

Circle all the items that shade $\frac{1}{4}$ of the whole.

How did you decide if the items shade $\frac{1}{4}$ of the whole? Explain your thinking.

© Copyright 2017 Education Development Center, Inc. Adapted from *Uncovering Student Thinking in Mathematics: 25 Formative Assessment Probes* by Cheryl Rose, Leslie Minton, and Carolyn Arline. Thousand Oaks, CA: Corwin Press.